TRAIL POST 2

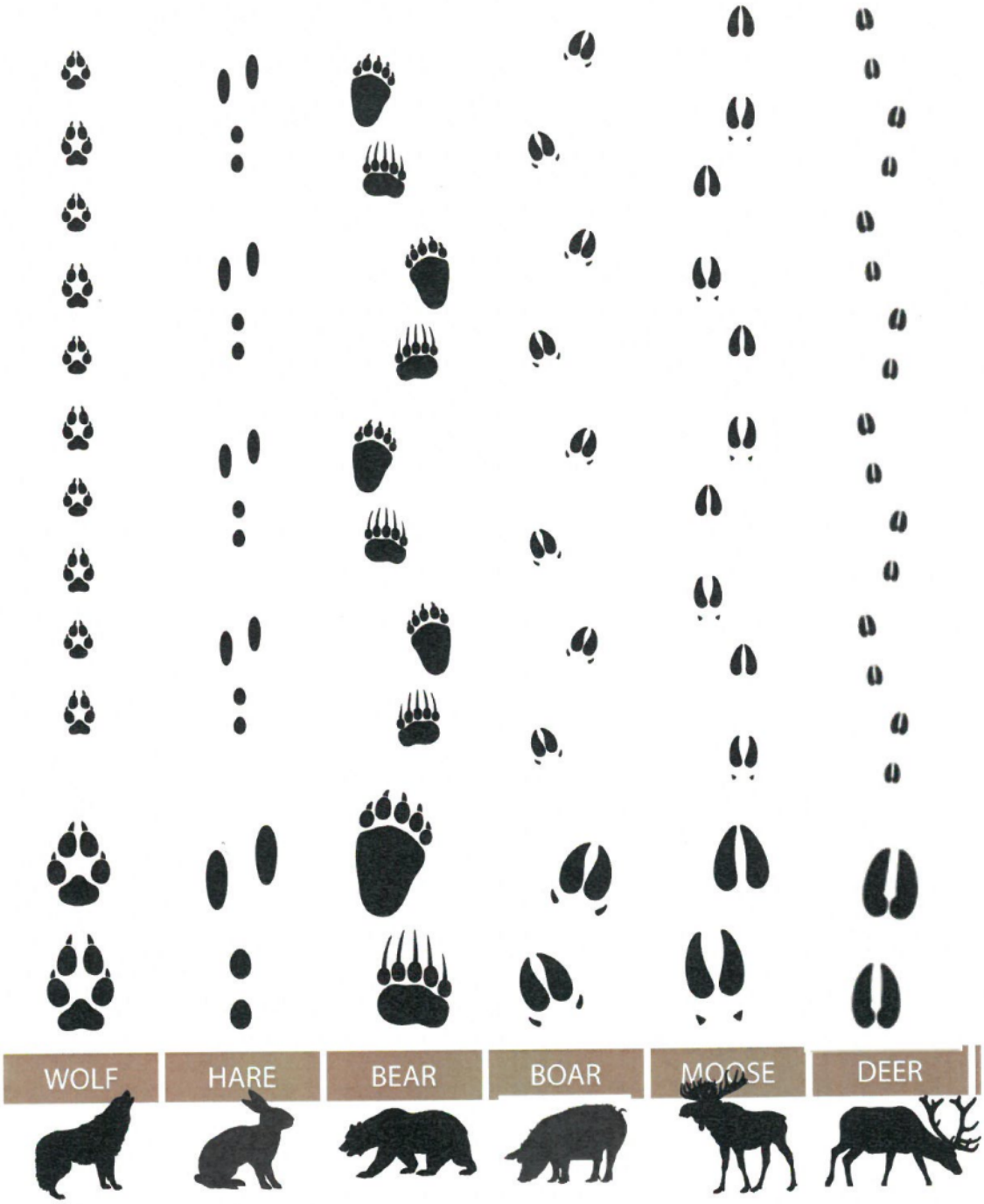

Trail Tracks

A group of campers came across all of these animal tracks! Help them figure out who was at camp.

While on a nature hike, some campers took pictures of animal tracks they found. They organized their pictures below. **Using this image determine how many tracks they found for each animal. Record your thinking on the next page.**

Teaching & Learning Collaborative

TRAIL POST 2

Record how many tracks the camper found for each animal.

			Number of animal tracks
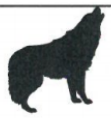	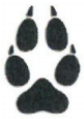	**Wolf**	
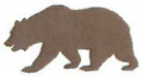	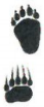	**Bear**	
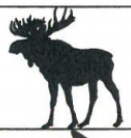	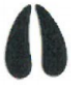	**Moose**	
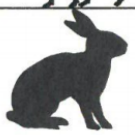	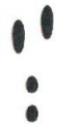	**Hare**	
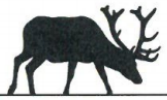	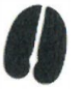	**Deer**	

Which animals have more tracks than a wolf? 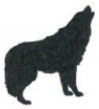 wolf 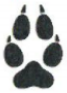

Which animals have less tracks than a deer? 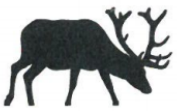 deer 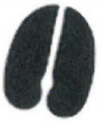

MATH 2+2=FUN CAMP IN
Teaching & Learning Collaborative

TRAIL POST 2

When the campers woke up they found all of these tracks on the ground! Use these tracks to help you answer the questions on the next page.

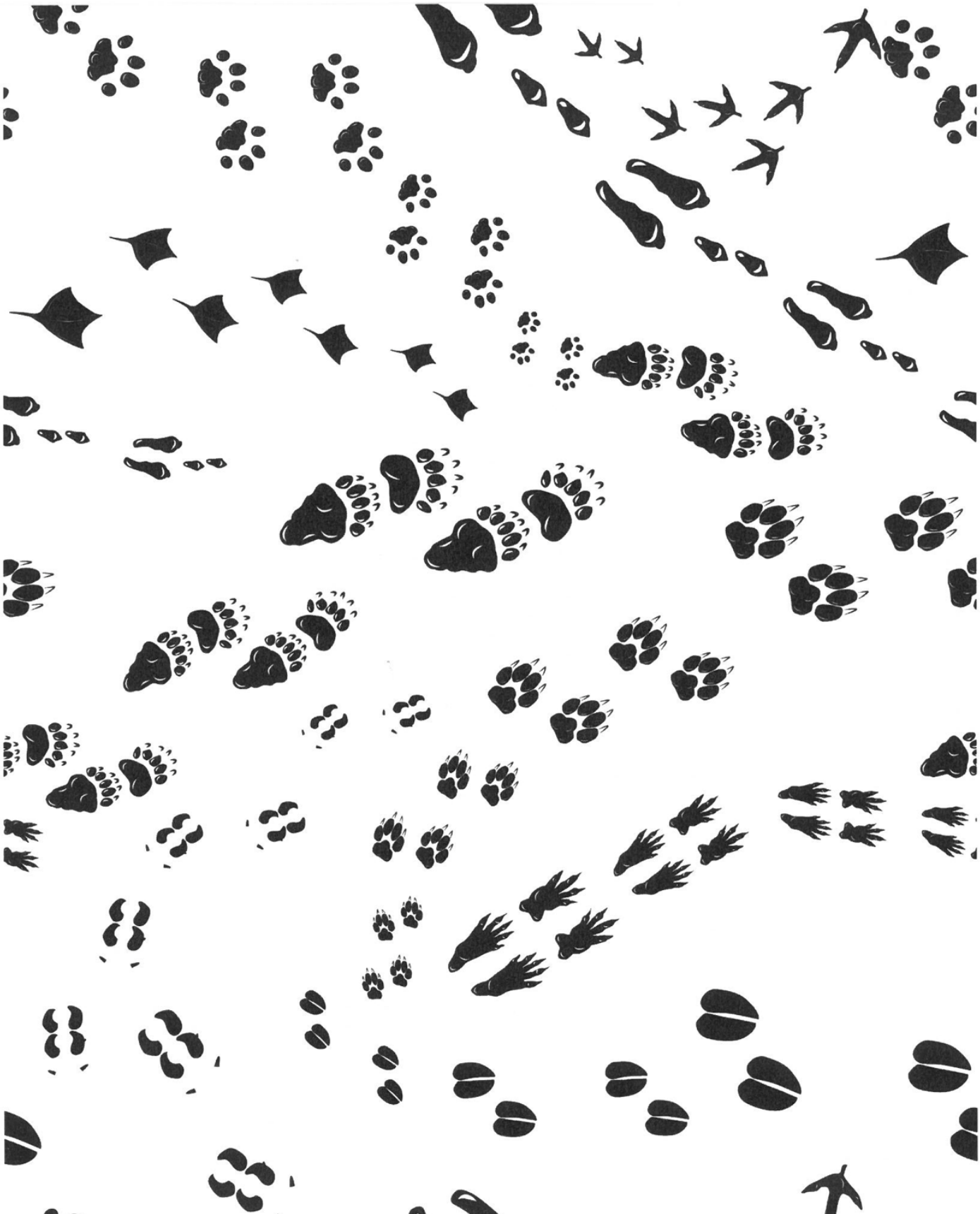

TRAIL POST 2

Use the picture of the animal tracks. Count to see how many tracks there are for each animal!

Animal	Track	How many tracks are there for each animal?
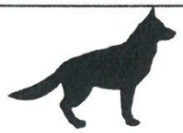 Dog	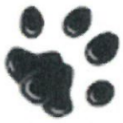	
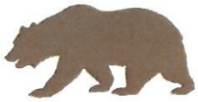 Bear	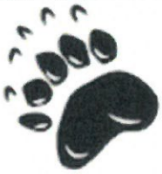	
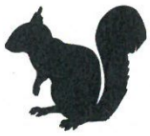 Squirrel	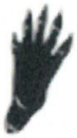	
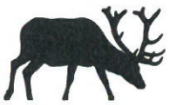 Deer	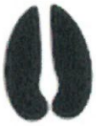	
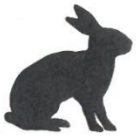 Rabbit	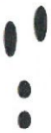	